# Array for Maths!

Write two multiplication sentences for each of these arrays. The first one has been done for you.

| | | |
|---|---|---|
| 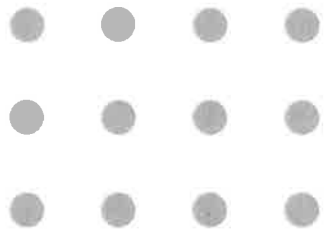 | 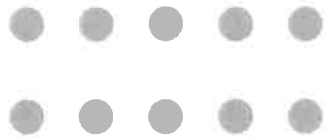 | 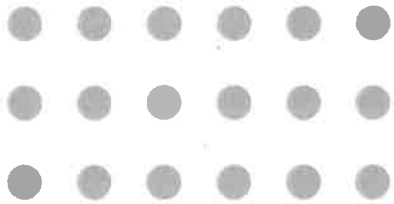 |
| 4 × 3 = 12 | | |
| 3 × 4 = 12 | | |
| 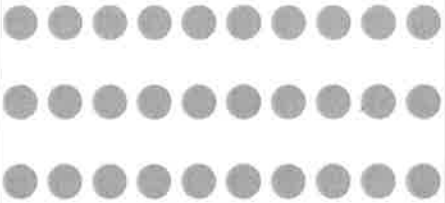 | 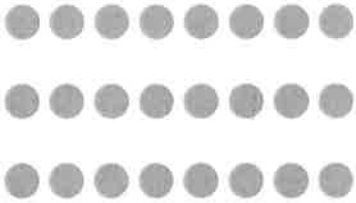 | 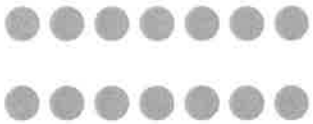 |
| | | |
| | | |

Write two division sentences for each of these arrays. Try using coloured pencils to group the dots.

| | | |
|---|---|---|
| 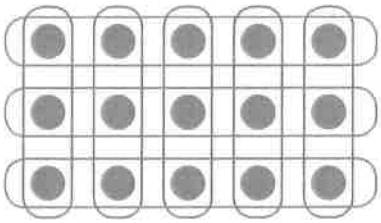 | 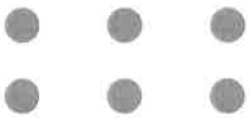 | 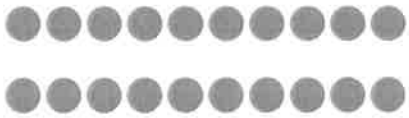 |
| 15 ÷ 5 = 3 | | |
| 15 ÷ 3 = 5 | | |
| 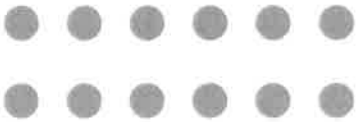 | 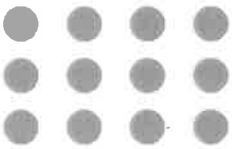 | 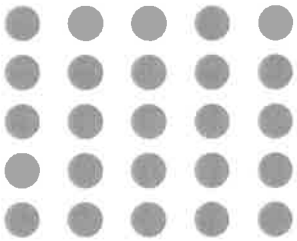 |
| | | |
| | | |

What do you notice about the last one? Talk to your helper.



visit twinkl.com